TASMANIAN ASSESSMENT, STANDARDS & CERTIFICATION

External Assessment 2024

Attach your candidate label here

MATHEMATICS METHODS

MTM415117

Section A

Pages: 20

Questions: 18

Information Sheet: 1

Preparation time for this exam: 15 minutes

Suggested working time: 80 minutes

Instructions:

Calculators are not allowed to be used in this section.

Section A will be collected after 80 minutes.

- There are **five (5) parts** to this section.
- Answer **all** questions and **all** items within each question.
- Write your answers in the spaces provided in this exam paper.
  - Spare diagrams have been provided at the end of Parts 1 and 2. Indicate in the box provided if you have used the spare diagrams.
- The exam is **three (3) hours** in length. It is suggested that you spend **approximately 80 minutes** in total answering the questions in this exam booklet.
- During the first 80 minutes you may move onto Section B, but you **cannot** use your calculator until told by your supervisor(s).
- The Mathematics Methods Information Sheet can be used throughout the exam.
- All answers must be written in **English**.
- You **must** make sure your answers address the listed criteria.

Marker use	
C4	/ 16
C5	/ 16
C6	/ 16
C7	/ 16
C8	/ 16

© Copyright for part(s) of this exam may be held by individuals and/or organisations other than Tasmanian Assessment, Standards and Certification.

Additional Exam Instructions

For questions worth **one (1)** mark, you are not required to show workings. Markers will look at the presentation of the answer(s) and at the argument(s) leading to the final answer(s).

For questions worth **two (2)** or more marks **you are required** to show relevant workings.

Marks will be allocated:

- according to the degree to which workings convey a logical line of reasoning, and
- for suitable justifications and explanations of methods and processes when requested.

Criteria

You **must** make sure your answers address:

- Criterion 4 understand polynomial, hyperbolic, exponential and logarithmic functions
- Criterion 5 understand circular functions
- Criterion 6 use differential calculus in the study of functions
- Criterion 7 use integral calculus in the study of functions
- Criterion 8 understand binomial and normal probability distributions and statistical inference.

Guide to Exam Structure

	Parts	Questions available	Questions to answer	Suggested working time	Marks available
Section A	Part 1	4	4	16 minutes	16 marks
	Part 2	4	4	16 minutes	16 marks
	Part 3	3	3	16 minutes	16 marks
	Part 4	4	4	16 minutes	16 marks
	Part 5	3	3	16 minutes	16 marks
Totals		**18**	**18**	**80 minutes**	**80 marks**
Section B	Part 1	4	4	20 minutes	20 marks
	Part 2	3	3	20 minutes	20 marks
	Part 3	4	4	20 minutes	20 marks
	Part 4	4	4	20 minutes	20 marks
	Part 5	4	4	20 minutes	20 marks
Totals		**19**	**19**	**100 minutes**	**100 marks**
Totals		**37**	**37**	**180 minutes (3 hours)**	**180 marks**

Part 1

Marker use

- Answer **all** questions in this part.
- This part assesses **Criterion 4**.

Question 1

Given that $f(x) = 4e^{2x-3}$

a) State the domain and range of $f(x)$. /2

.....

.....

b) Find the inverse $f^{-1}(x)$. /3

.....

.....

.....

.....

.....

.....

c) State the domain of $f^{-1}(x)$. /1

.....

.....

Question 2

Marker use

Determine the coefficient of x^3 in $(2x-3)^5$.

/3

.....

.....

.....

.....

Question 3

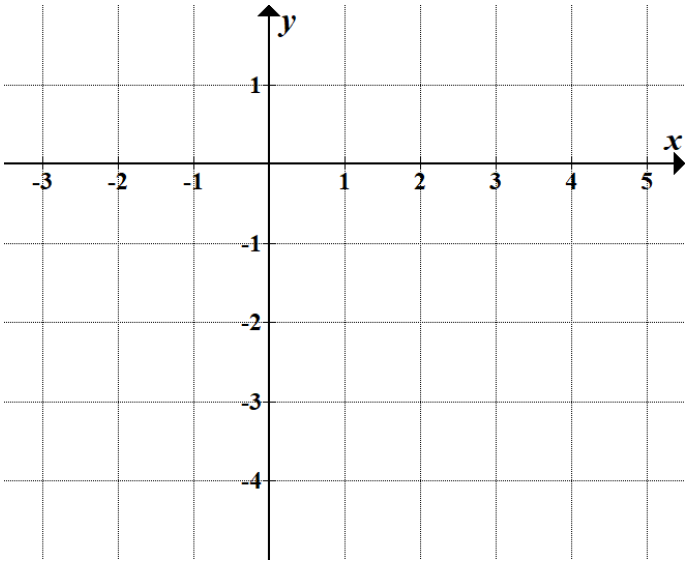

Figure 1

Using Figure 1, sketch the graph of $f(x) = \log_2(x+2) - 2$.

Include asymptotes and intercepts in your sketch.

/3

Spare diagram used (X) ☐

.....

.....

.....

.....

.....

Question 4

Marker use

For the function $f(x) = \sqrt{9(4x-8)} + 2$

a) Using algebra express $f(x)$ in the form $y = a\sqrt{x-h} + k$. /2

.....

.....

.....

.....

b) State the transformations required (in order) from $y = \sqrt{x}$ to transform $f(x)$ into the form $y = a\sqrt{x-h} + k$. /2

.....

.....

.....

Total P1 /16

Spare Diagram

Marker use

Question 3

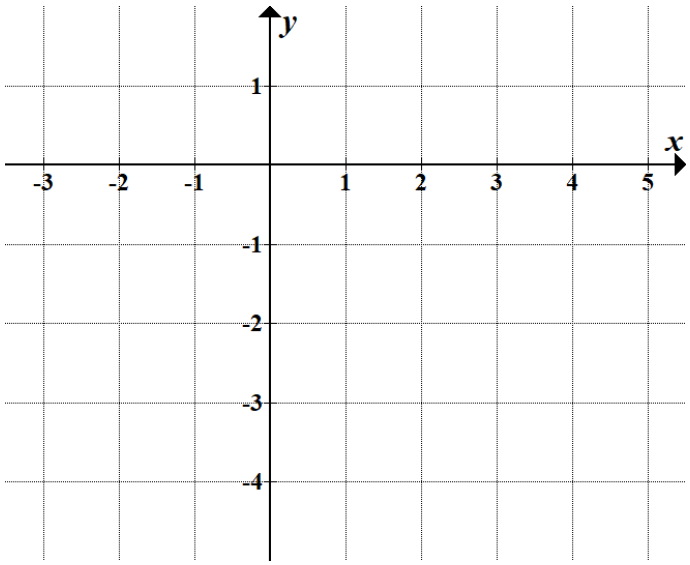

Part 2

Marker use

- Answer **all** questions in this part.
- This part assesses **Criterion 5**.

Question 5

a) Convert $-135°$ into radians.

/1

.....

b) Convert $\frac{11\pi}{6}$ into degrees.

/1

.....

Question 6

Give exact values of the following:

a) $\cos(-150°)$

/2

.....

.....

.....

b) $\tan\left(\frac{3\pi}{4}\right)$

/2

.....

.....

.....

Question 7

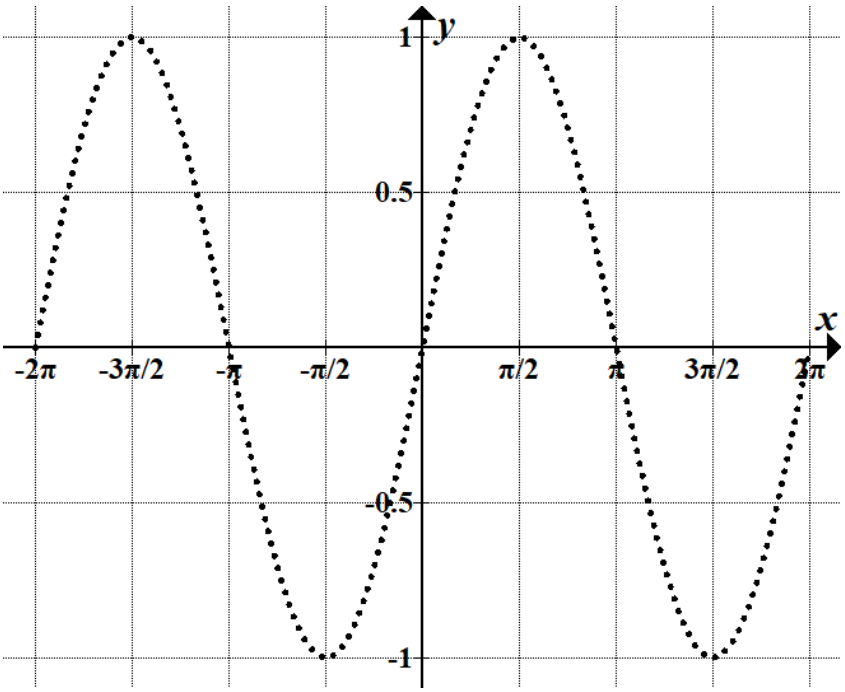

Figure 2

Marker use

Given the graph of $y = \sin(x)$ below, for $x \in [-2\pi, 2\pi]$

Spare diagram used (X) ☐

a) Using Figure 2, sketch on the same axes the graph of $y = -\sin\left(x - \frac{\pi}{2}\right)$.

/3

.....

.....

b) Which trigonometric function has the same graph as the one you drew in a)?

/1

.....

.....

c) Calculate $-\sin\left(\frac{\pi}{3} - \frac{\pi}{2}\right)$.

/2

.....

.....

Question 8

Marker use

Given that $\sin x = -\frac{4}{7}$ and $-\pi \leq x \leq -\frac{\pi}{2}$, calculate:

a) $\cos x$

/3

.....

.....

.....

.....

.....

b) $\tan x$

/1

.....

.....

Total P2

/16

Spare Diagram

Marker use

Question 7 a)

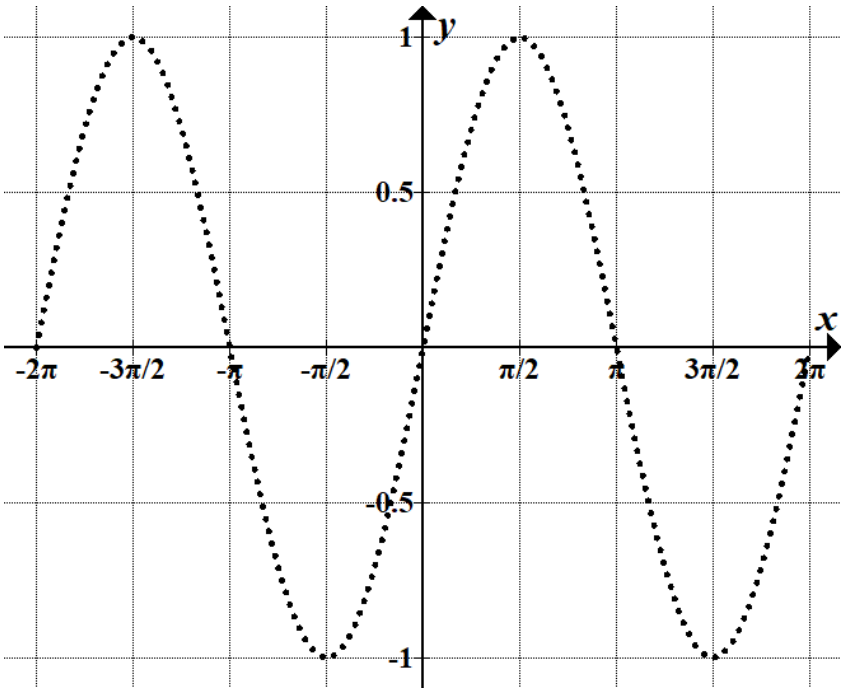

Part 3

Marker use

- Answer **all** questions in this part.
- This part assesses **Criterion 6**.

Question 9

Differentiate the following

a) $y = 3\cos(\pi x) + 6\tan(2x)$

..... /2

.....

b) $y = 6x^3 - x + \pi - \frac{2}{x^3} + x^{\frac{3}{2}}$

..... /2

.....

c) $y = e^{4x+1}\log_e(2x-3)$

..... /3

.....

.....

Question 10

Show that the derivative of $f(x) = \frac{\ln(x)}{e^x}$ is equal to $f'(x) = \frac{1-xln(x)}{xe^x}$. /3

.....

.....

.....

.....

.....

.....

Question 11

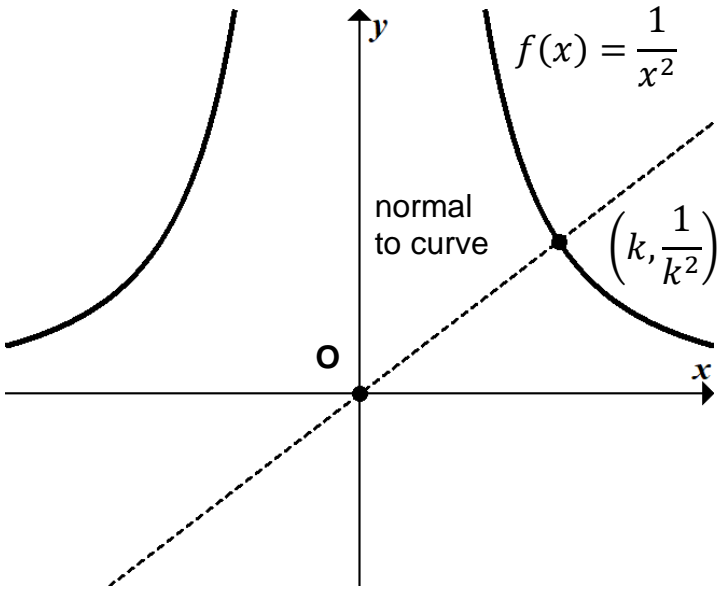

Figure 3

Marker use

A normal to the curve $f(x) = \frac{1}{x^2}$ is drawn at $x = k$.

One example of a solution is shown in Figure 3.

a) Using Figure 3, show that the gradient of the normal at $x = k$ is equal to $\frac{k^3}{2}$.

/3

.....

.....

.....

.....

b) Find the exact values of k such that the normal passes through the origin, O.

/3

.....

.....

.....

.....

Total P3

/16

Part 4

Marker use

- Answer **all** questions in this part.
- This part assesses **Criterion 7.**

Question 12

a) Evaluate

$$\int \sqrt{2x-3}\,dx$$

/2

.....

.....

.....

.....

b) Evaluate

$$\int \frac{e^{5x+1}}{e^{2x-3}}\,dx$$

/2

.....

.....

.....

.....

Question 13

Marker use

a) Show that the derivative of $y = (\ln x)^2$ is $\frac{dy}{dx} = \frac{2\ln x}{x}$.

/2

.....

.....

b) Hence evaluate the integral:

/3

$$\int_1^e \frac{\ln x}{2x}\,dx$$

.....

.....

.....

.....

.....

.....

.....

.....

Question 14

a) Determine

/2

$$\int_{-1}^{2} (6x - 6x^2)\,dx$$

.....

.....

.....

.....

b) Explain why the answer to a) is negative.

/1

.....

.....

Question 15

Marker use

The graph of $f(x)$ has a stationary point at $(2, 5)$.

It also has a y-intercept at –5.

Its derivative is in the form $f'(x) = -3x^2 + ax + b$, for $a,\ b \in \mathbb{R}$.

Determine the function $f(x)$

/4

.....

.....

.....

.....

.....

.....

.....

.....

Total P4

/16

Part 5

Marker use

- Answer **all** questions in this part.
- This part assesses **Criterion 8.**

Question 16

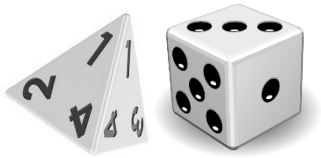

A new casino game is being featured where the player rolls a four and a six-sided die simultaneously. The game costs $1 to play.

If the 4-sided die rolls higher than the 6-sided die, the player wins $3 (including the $1 to play).

If the 4-sided die rolls the same as the 6-sided die, the player receives their $1 back.

If the 4-sided die rolls lower than the 6-sided die, the player loses their $1.

a) Complete the Table 1 for the earnings for the player: /1

Earnings for Player		**Six-Sided Die Roll**					
		1	2	3	4	5	6
Four-Sided Die Roll	1	0	−1	−1	−1	−1	−1
	2	2					
	3	2		0			
	4	2					

Table 1

b) A random variable x is defined as the earnings for the player. /2

Complete the probability distribution table (Table 2) for the random variable x.

x	−1	0	2
$P(X = x)$			

Table 2

c) Calculate $E(X)$. Is this a fair game? /2

.....

.....

.....

.....

Question 16 continues

Question 16 continued

Marker use

d) Calculate $var(X)$.

/2

.....

.....

.....

.....

.....

.....

Question 17

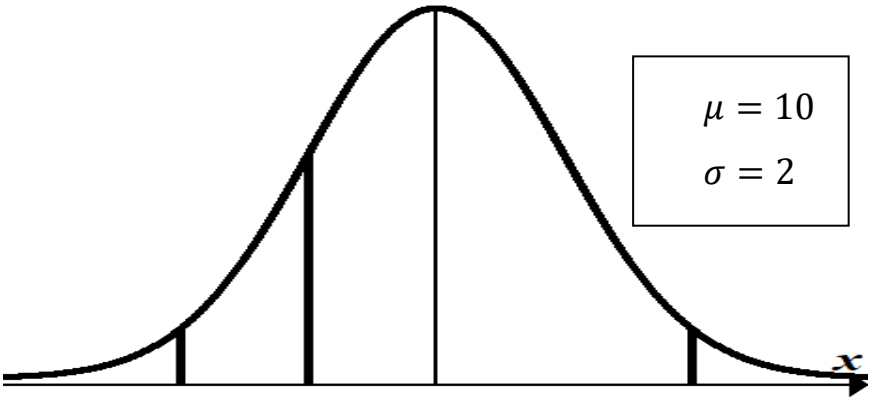

Figure 4

A random variable X is normally distributed with a mean of 10 and a standard deviation of 2.

Using the approximate values for areas of the normal distribution, find values for the following:

a) $\mathrm{P}(6 \leq X \leq 14)$

/1

.....

.....

Question 17 continues

Question 17 continued

Marker use

b) $\mathrm{P}(6 \leq X \leq 8)$

..... /2

.....

c) Find the value of x so that $\mathrm{P}(X \geq x) = 0.0015$.

..... /2

.....

.....

Question 18

The probability of a machine in a factory producing a defective item is $\frac{1}{10}$.

X is a random variable given by the number of defective items produced when 4 items are made.

Calculate exact values for the following probabilities:

a) $\mathrm{P}(X = 3)$

..... /2

.....

.....

b) $\mathrm{P}(X < 3)$

..... /2

.....

.....

.....

.....

.....

End of Section A

Total P5 /16

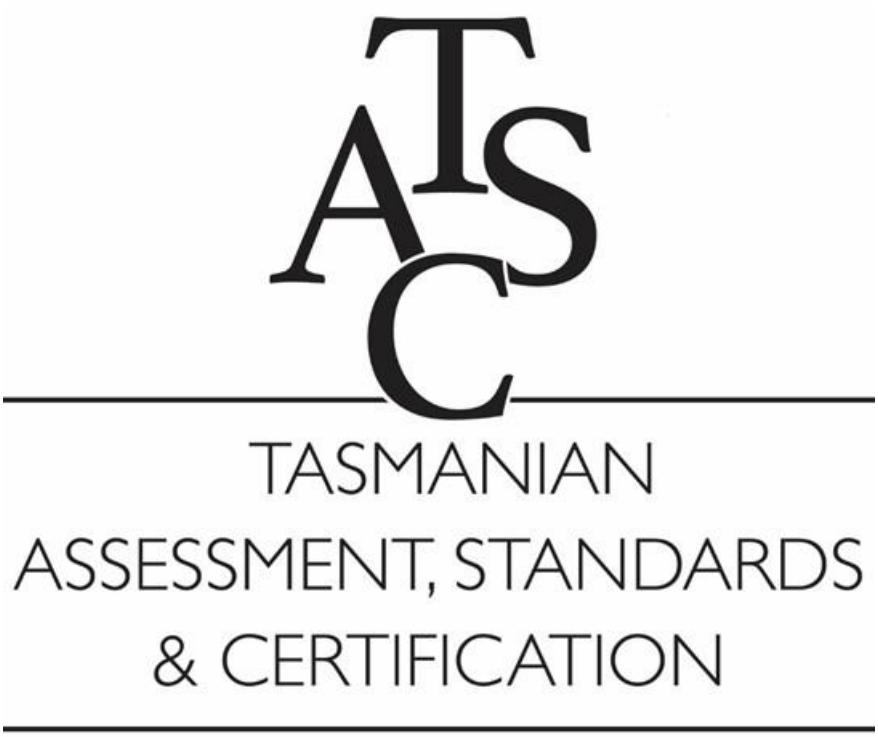

This exam paper and any materials associated with this exam

(including answer booklets, cover sheets, rough note paper, or information sheets)

remain the property of Tasmanian Assessment, Standards and Certification.

© Copyright for part(s) of this exam may be held by individuals and/or organisations other than Tasmanian Assessment, Standards and Certification.

TASMANIAN ASSESSMENT, STANDARDS & CERTIFICATION

External Assessment 2024

Attach your candidate label here

MATHEMATICS METHODS

MTM415117

Section B

Pages: 32

Questions: 19

Information Sheet: 1

Suggested working time: 100 minutes

Instructions:

Calculators are allowed to be used in this section.

- There are **five (5) parts** to this section.
- Answer **all** questions and **all** items within each question.
- Write your answers in the spaces provided in this exam paper.
  - Spare diagrams have been provided at the end of Parts 1, 2, 3 and 5. Indicate in the box provided if you have used the spare diagrams.
- The exam is **three (3) hours** in length. It is suggested that you spend **approximately 100 minutes** in total answering the questions in this exam booklet.
- During the first 80 minutes you may move onto Section B, but you **cannot** use your calculator until told by your supervisor(s).
- The Mathematics Methods Information Sheet can be used throughout the exam.
- All answers must be written in **English**.
- You **must** make sure your answers address the listed criteria.

Marker use	
C4	/ 20
C5	/ 20
C6	/ 20
C7	/ 20
C8	/ 20

© Copyright for part(s) of this exam may be held by individuals and/or organisations other than Tasmanian Assessment, Standards and Certification.

Additional Exam Instructions

For questions worth **one (1)** mark, you are not required to show workings. Markers will look at the presentation of the answer(s) and at the argument(s) leading to the final answer(s).

For questions worth **two (2)** or more marks **you are required** to show relevant workings.

Marks will be allocated:

- according to the degree to which workings convey a logical line of reasoning, and
- for suitable justifications and explanations of methods and processes when requested.

Criteria

You **must** make sure your answers address:

- Criterion 4 understand polynomial, hyperbolic, exponential and logarithmic functions
- Criterion 5 understand circular functions
- Criterion 6 use differential calculus in the study of functions
- Criterion 7 use integral calculus in the study of functions
- Criterion 8 understand binomial and normal probability distributions and statistical inference.

Guide to Exam Structure

	Parts	Questions available	Questions to answer	Suggested working time	Marks available
Section A	Part 1	4	4	16 minutes	16 marks
	Part 2	4	4	16 minutes	16 marks
	Part 3	3	3	16 minutes	16 marks
	Part 4	4	4	16 minutes	16 marks
	Part 5	3	3	16 minutes	16 marks
Totals		**18**	**18**	**80 minutes**	**80 marks**
Section B	Part 1	4	4	20 minutes	20 marks
	Part 2	3	3	20 minutes	20 marks
	Part 3	4	4	20 minutes	20 marks
	Part 4	4	4	20 minutes	20 marks
	Part 5	4	4	20 minutes	20 marks
Totals		**19**	**19**	**100 minutes**	**100 marks**
Totals		**37**	**37**	**180 minutes (3 hours)**	**180 marks**

Part 1

Marker use

- Answer **all** questions in this part.
- This part assesses **Criterion 4**.

Question 19

Solve

$$2\log_3 x - \log_3(x-1) = \log_3(x+3)$$

/3

Show all algebraic working in your answer.

.....

.....

.....

.....

.....

.....

Question 20

The number of Carbon-14 atoms in a sample is given by the equation

$$\boldsymbol{A = A_0 e^{-kt}}$$

where A_0 is the initial number of atoms, k is a constant, and A is the number of atoms remaining t years later.

a) If A is equal to half the value of A_0 after 5730 years, find the value of k.

Give your answers to 6 decimal places.

/2

.....

.....

.....

.....

Question 20 continues

Question 20 continued

Marker use

b) Hence find the age of a sample of Carbon-14 atoms if there is instead 70% of the initial number remaining.

/2

.....

.....

.....

.....

Question 21

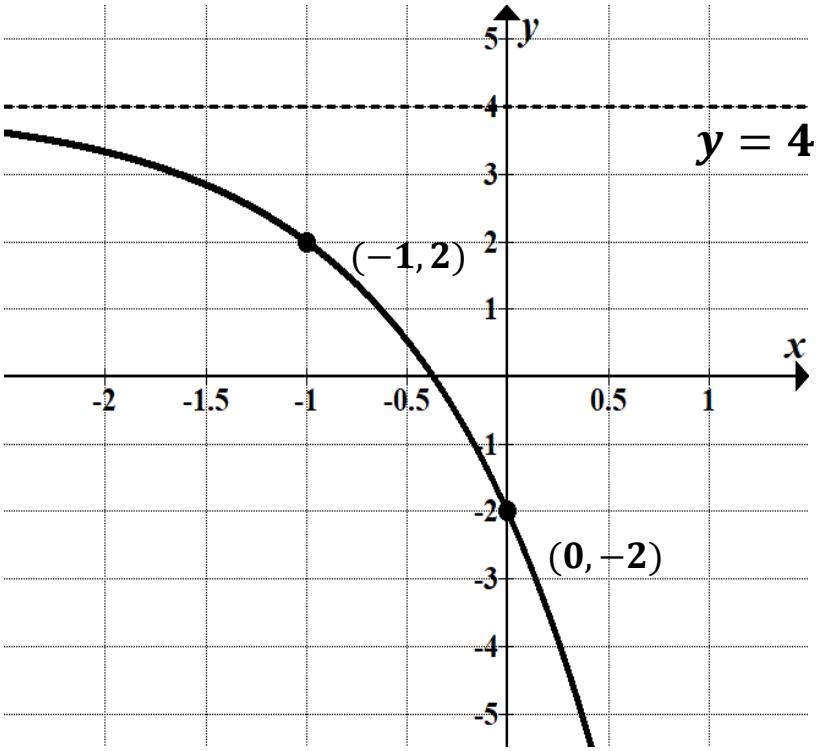

Figure 5

Marker use

The graph in Figure 5 is in the form:

$$f(x) = a \times b^x + k, \quad x \in \mathbb{R}$$

a) Using Figure 5, State the value of k.

/1

.....

.....

b) Determine the equation of $f(x)$.

/3

.....

.....

.....

.....

.....

.....

.....

Exam continues over the page

Blank Page

Question 22

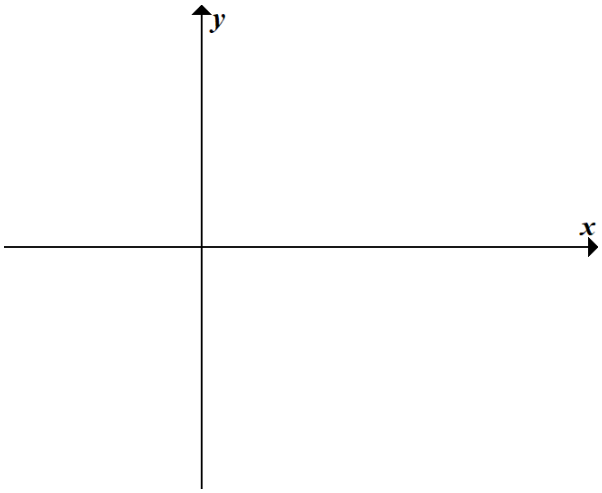

Figure 6

Marker use

a) Using Figure 6, sketch the graph of the hyperbola: /3

$$f(x) = \frac{a}{x - b}$$

for $a > 0$ and $b > 0$ where $x \in \mathbb{R}\backslash\{b\}$.

Include asymptotes and exact values for intercepts in your sketch.

Spare diagram used (X) ☐

.....

.....

.....

.....

b) Consider $g(x) = x^{-2}$ and $f(x) = \frac{a}{x-b}$. /2

Determine the function $g(f(x))$

.....

.....

.....

.....

Question 22 continues

Question 22 continued

Marker use

c) State the domain and range for $g(f(x))$.

/2

.....

.....

d) Find the function $f(x)$ such that:

/2

$$g\big(f(x)\big) = 3(x-4)^2$$

.....

.....

.....

.....

Total P1

/20

Spare Diagram

Marker use

Question 22 a)

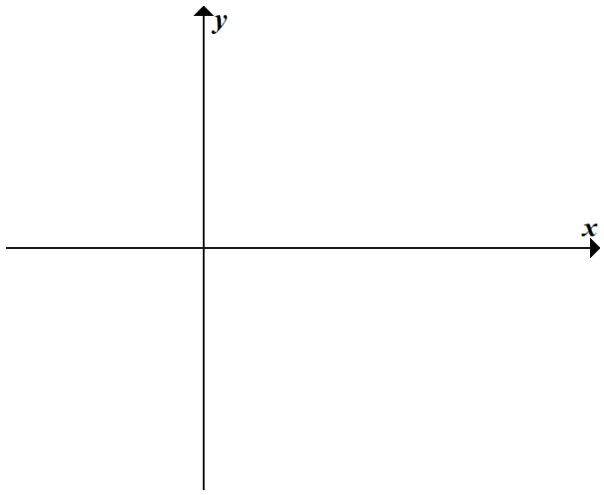

Exam continues over the page

Blank Page

Part 2

Marker use

- Answer **all** questions in this part.
- This part assesses **Criterion 5**.

Question 23

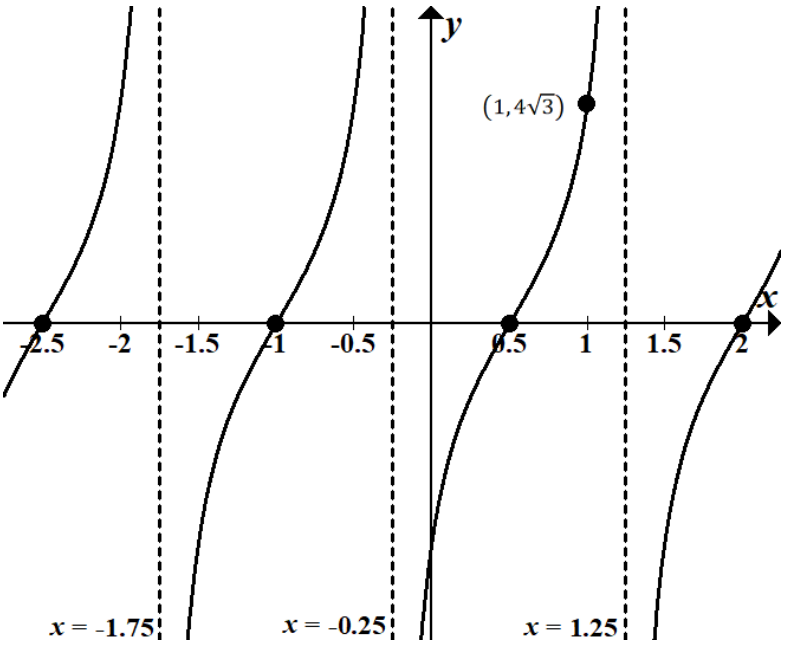

Figure 7

The graph below is in the form

$$y = a\tan n(x + b)$$

where x is given in radians.

Spare diagram used (X) ☐

a) What is the period for this graph?

..... /1

b) Find the equation for the graph in Figure 7.

..... /3

.....

.....

.....

.....

Question 24

Marker use

a) Solve algebraically the equation

$$\sin\left(3x - \frac{\pi}{2}\right) + 1 = \frac{1}{2}$$

for $0 \leq x \leq \pi$.

/4

.....

.....

.....

.....

.....

.....

.....

.....

b) By considering the period of the equation $y = \sin\left(3x - \frac{\pi}{2}\right)$, find three more solutions in the interval $[\pi, 2\pi]$.

/3

.....

.....

.....

.....

.....

.....

Question 25

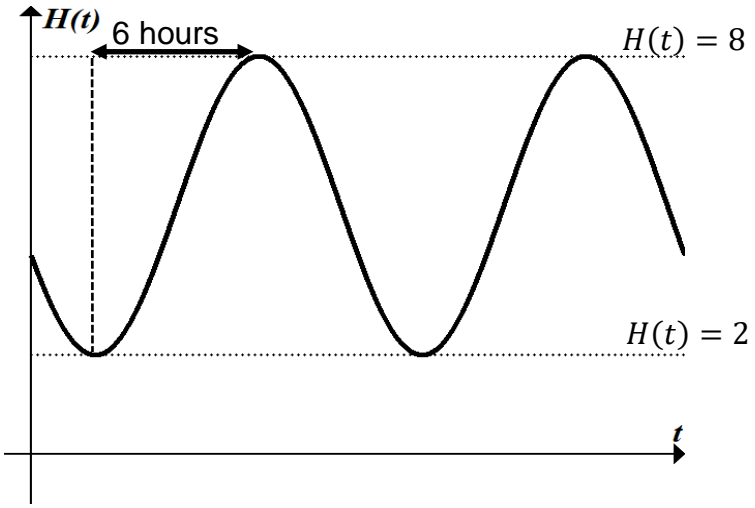

Figure 8

Marker use

The height of the water level at the entrance of a harbour follows a sinusoidal pattern.

Low tide has a height of 2 m and 6 hours later the following high tide is 8 m.

The height of the tide can be modelled by the equation:

$\boldsymbol{H(t) = a\sin\big(n(t+b)\big) + c}$, where $\boldsymbol{t}$ is hours after midnight.

Spare diagram used (X) ☐

a) Using Figure 8, calculate **first** the values of a, n and c. /3

.....

.....

.....

.....

b) One night, the height of the water at midnight is 4 m and falling.

Find an appropriate value for b to three decimal places. /3

.....

.....

.....

.....

.....

.....

Question 25 continues

Question 25 continued

Marker use

c) A boat is only able to pass through the harbour when the depth of the water is 7 m or greater. During which times (to the nearest minute) of the day can the boat pass through?

/3

.....

.....

.....

.....

Total P2

/20

Spare Diagrams

Marker use

Question 23

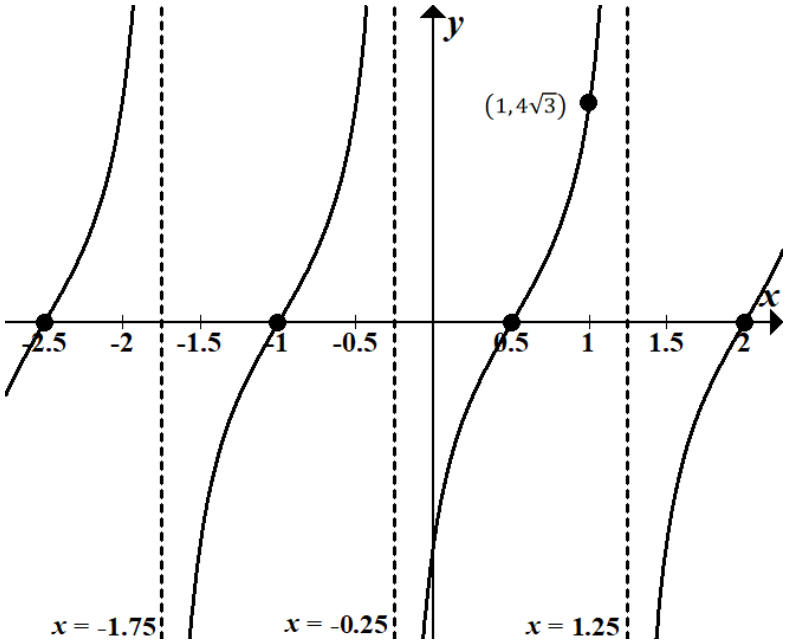

Question 25

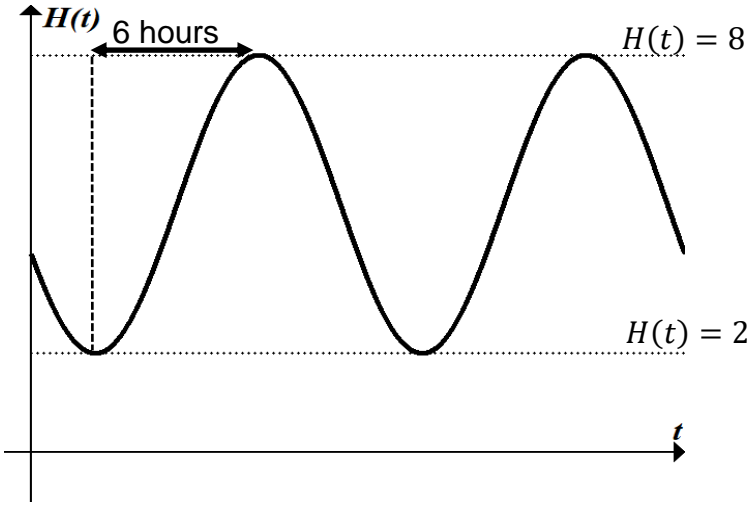

Blank Page

Part 3

Marker use

- Answer **all** questions in this part.
- This part assesses **Criterion 6**.

Question 26

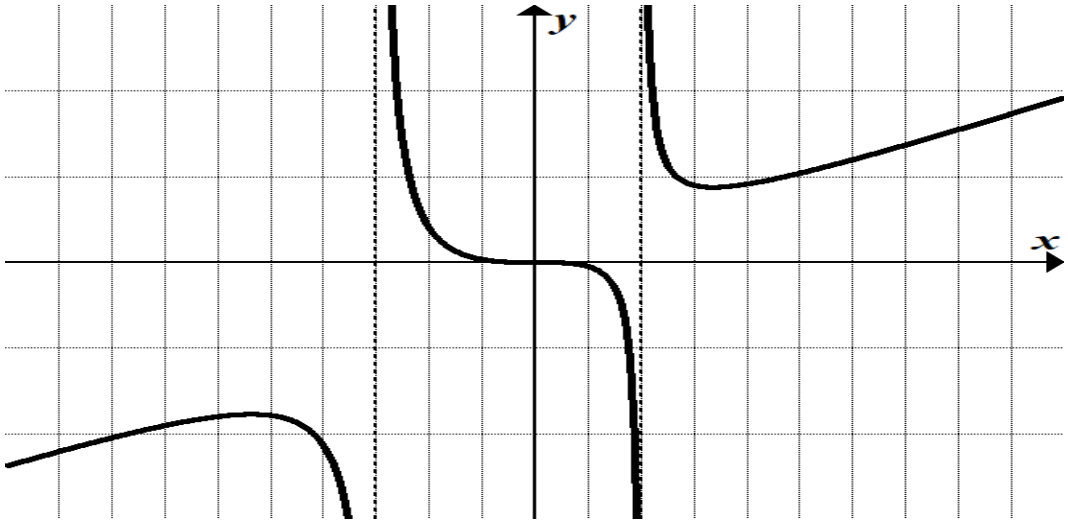

Figure 9

Sketch the derivative of the function below on the same axes.

Note that no working is required to be shown for this question. /3

Spare diagram used (X) ☐

Question 27

Find and classify the stationary point(s) of the function /5

$$f(x) = x\,e^{2x}$$

Show all algebraic working.

.....

.....

.....

.....

.....

.....

.....

.....

Question 28

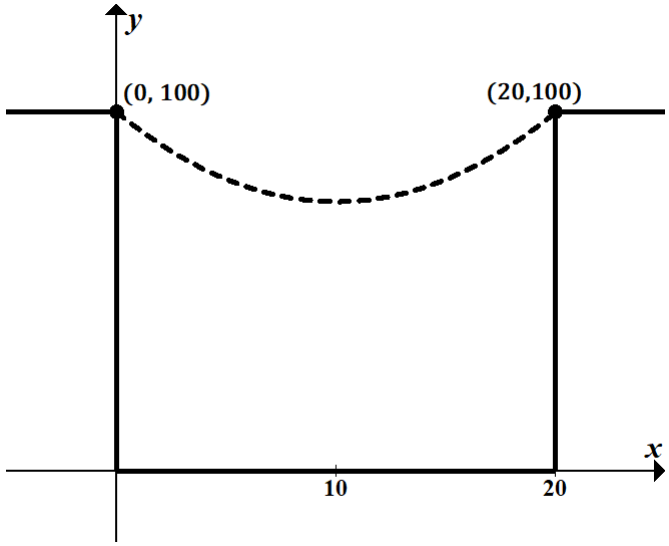

Figure 10

Marker use

A chain is hung across a canyon from the points $(0,100)$ and $(20,100)$.

The height of the chain above ground level can be modelled by the equation

$$H(x) = a(x-b)^2 + c \text{ for } a \neq 0$$

So that the chain is not too steep, the value of the rate of change at $x = 20$ is 5 m/m

(i.e. vertical metres per horizontal metres).

Find the minimum value of the height of the chain above ground level.

/5

.....

.....

.....

.....

.....

.....

.....

.....

.....

.....

Question 29

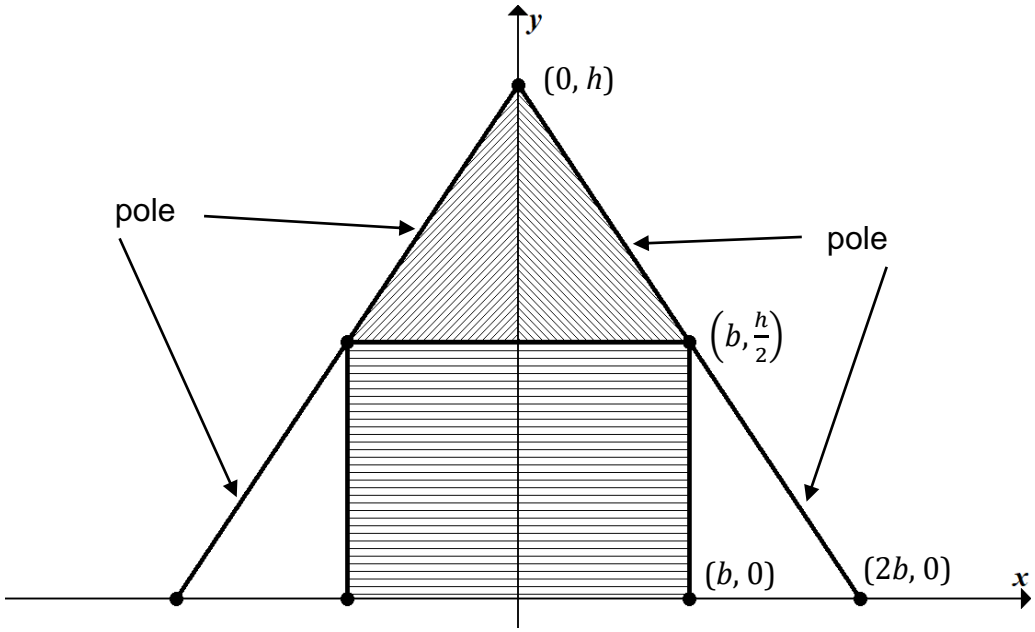

Figure 11

Marker use

A camping equipment manufacturer wants to design a new tent.

A rear view is shown below.

A pole that attaches from the ground $(2b, 0)$ to the top $(0, h)$ is 4 m long.

a) Show that $h = 2\sqrt{4 - b^2}$.

/2

.....

.....

.....

.....

b) Given that the shaded area of the tent is $\frac{3bh}{2}$,

find an expression for the area in terms of b.

/1

.....

.....

.....

.....

.....

Question 29 continues

Question 29 continued

Marker use

c) Find algebraically the values of b and h that give the maximum area.

Note: You do **not** need to justify that it is a maximum.

/4

.....

.....

.....

.....

.....

.....

.....

.....

.....

.....

.....

.....

.....

.....

.....

.....

Total P3

/20

Spare Diagram

Marker use

Question 26

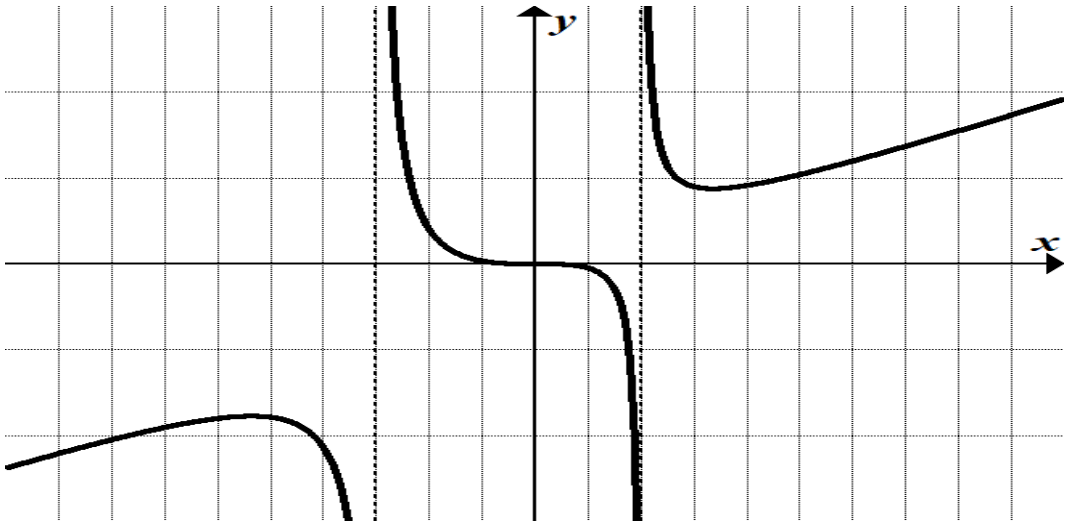

Part 4

Marker use

- Answer **all** questions in this part.
- This part assesses **Criterion 7.**

Question 30

Write expressions for the shaded area enclosed by the functions in the following situations:

a)

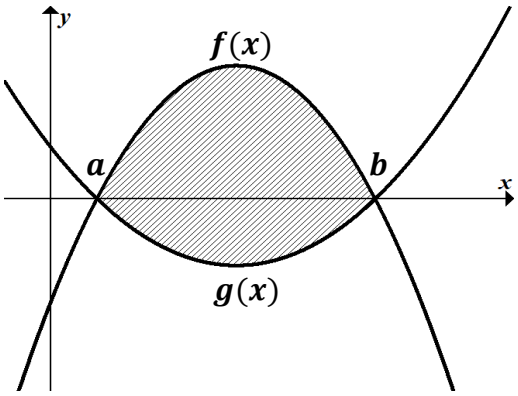

Figure 12

/1

.....

.....

b)

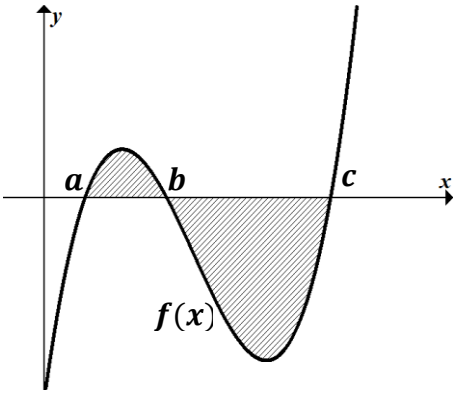

Figure 13

/1

.....

.....

Question 30 continues

Question 30 continued

Marker use

c)

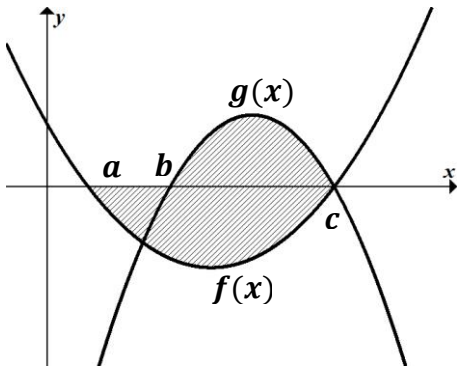

Figure 14

/1

.....

.....

Question 31

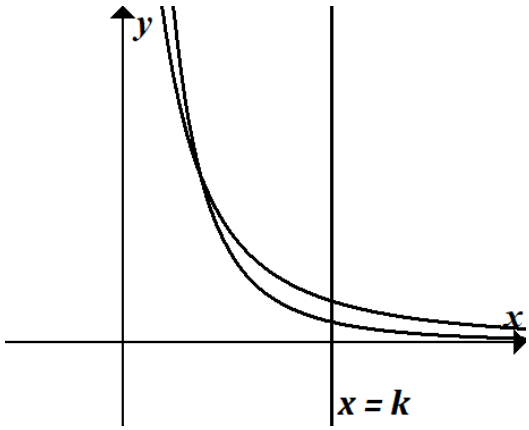

Figure 15

Find the value of k, where $k > 1$, such that the area enclosed between the line $x = k$ and the curves $y = \frac{1}{x^3}$ and $y = \frac{1}{x^2}$ is equal to $\frac{1}{8}$.

Show all working in your answer.

/4

.....

.....

.....

.....

.....

.....

.....

Question 32

Marker use

A popcorn maker produces popcorn at a rate of

$$\frac{dP}{dt} = -15t^2 + 60t + 5\sin(2\pi t)$$

Where P is the number of pieces of popcorn produced in t minutes.

It begins producing popcorn at $t = 0$ and ends when $\frac{dP}{dt} = 0$ once more.

a) Find the value of $\frac{dP}{dt}$ at $t = 1$ minute.

/1

.....

.....

b) Find the time at which popcorn production ends.

/2

.....

.....

.....

.....

c) Find the equation of the function $P(t)$.

/3

.....

.....

.....

.....

d) Hence, find the total amount of popcorn pieces produced.

/2

.....

.....

.....

.....

.....

.....

Question 33

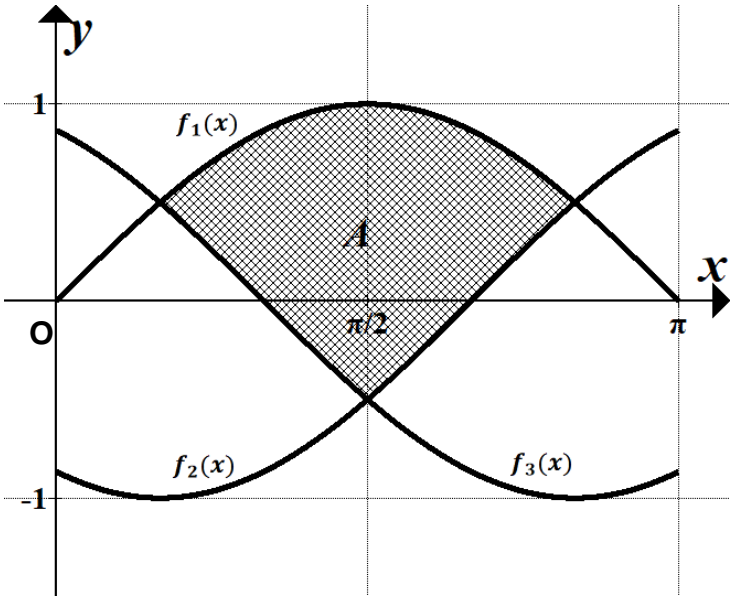

Figure 16

Marker use

The three functions are sketched in Figure 16 in the domain $[0, \pi]$:

$$f_1(x) = \sin(x)$$

$$f_2(x) = \sin\left(x - \frac{2\pi}{3}\right)$$

$$f_3(x) = \sin\left(x + \frac{2\pi}{3}\right)$$

a) Identify all the boundaries of the area A above. /2

.....

.....

.....

.....

b) Determine the exact value for the area of A. /3

.....

.....

.....

.....

Total P4 /20

Part 5

Marker use

- Answer **all** questions in this part.
- This part assesses **Criterion 8.**

Question 34

A world-renowned chef randomly samples 10 vastly different ice-cream flavours.

Let X be the binomial random variable of how many of these she likes, each with a probability of $\frac{3}{10}$ of success.

From these 10 flavours:

a) i. find the probability that she will like more than 5 flavours. /2

.....

.....

ii. find the probability that she will like exactly 5 flavours. /1

.....

.....

b) Calculate the mean and variance for this distribution. /2

.....

.....

Question 35

200 random people are surveyed and 70 say that they prefer honey to jam on their toast.

A confidence interval for the true proportion of the population who prefer honey is $(0.2945,\ 0.4055)$. /4

Find the level of confidence that generates this interval.

Show full working in your answer.

.....

.....

.....

.....

Question 36

Marker use

A normal distribution has 10% above 30 and 25% below 10.

a)

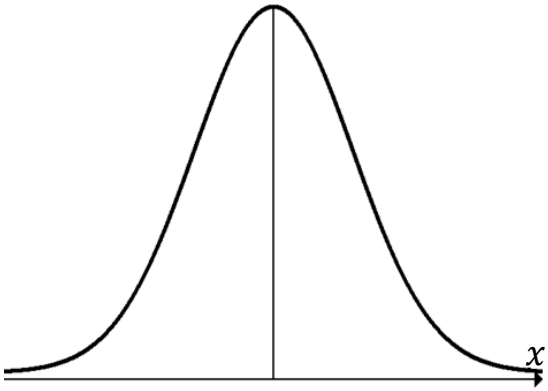

Figure 17

Using Figure 17, sketch a diagram representing the information above. /1

Spare diagram used (X) ☐

b) Find μ and σ to two decimal places. /4

.....

.....

.....

.....

.....

.....

.....

.....

c) If instead, 25% of its area is above 30 and 10% of its area is below 10, state the new values of μ and σ. /1

.....

.....

Question 37

Marker use

A recent survey of 1000 people undertaken by a particular puffer jacket company found that 50% of respondents own a puffer jacket made by that company.

a) Show that the 95% confidence interval for this survey finding is (46.80%, 53.10%), i.e. a margin of error of 3.10%, to 2 decimal places. /2

.....

.....

.....

.....

.....

.....

Company management want p to increase so that when another 1000 people are surveyed in a year's time, the margin of error is now 2%. The confidence interval for the new survey will still be 95%.

b) What value of $\hat{p}$ would be required for this to occur? /3

Is this a reasonable increase in the proportion of puffer jacket ownership in 1 year?

.....

.....

.....

.....

.....

.....

Total P5 /20

Spare Diagram

Question 36 a)

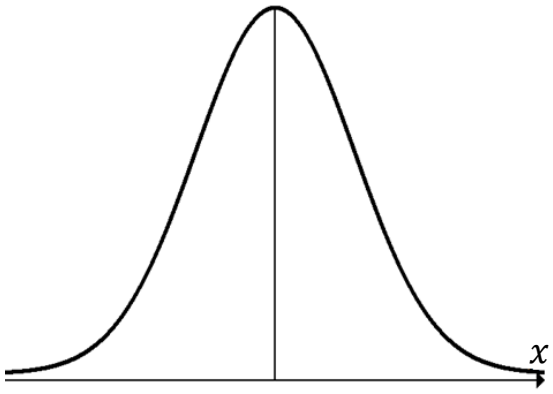

End of Section B

Blank Page

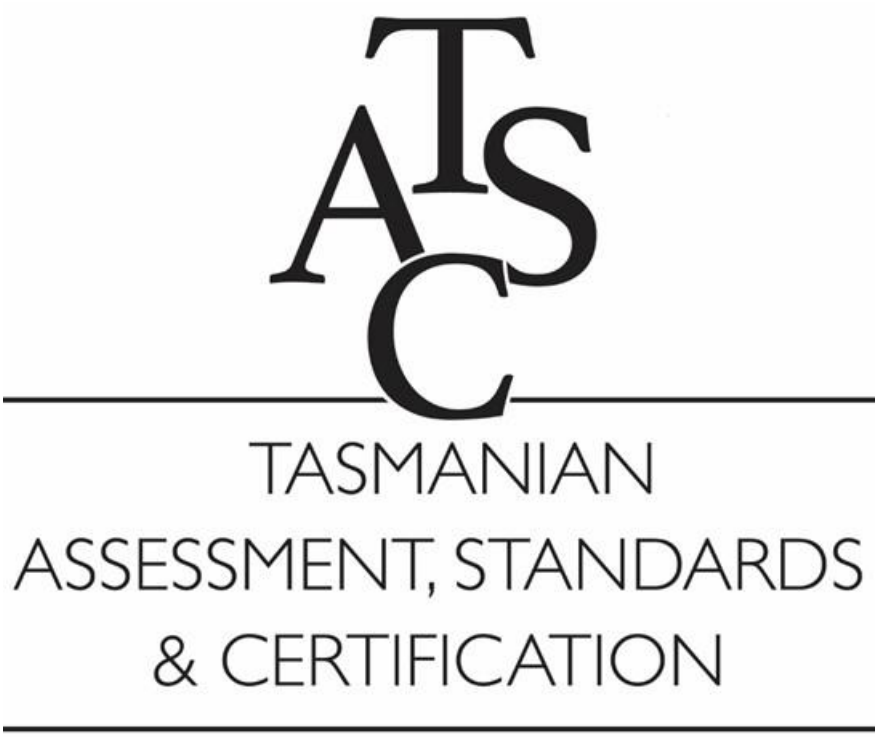

This exam paper and any materials associated with this exam

(including answer booklets, cover sheets, rough note paper, or information sheets)

remain the property of Tasmanian Assessment, Standards and Certification.

© Copyright for part(s) of this exam may be held by individuals and/or organisations other than Tasmanian Assessment, Standards and Certification.